Cén t-am é ?

(1)

(a)

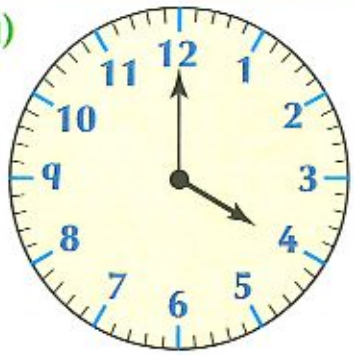

a chlog

(b)

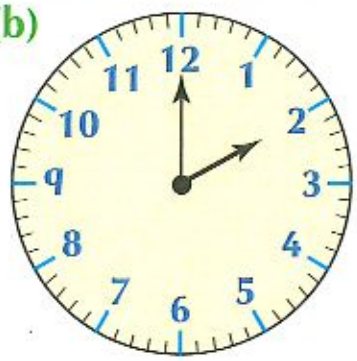

a chlog

(c)

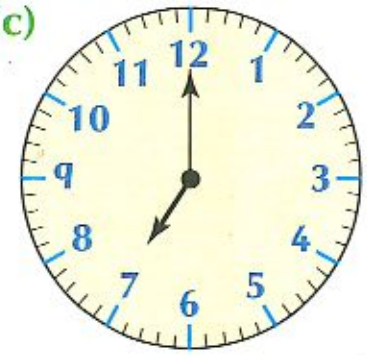

a chlog

(d)

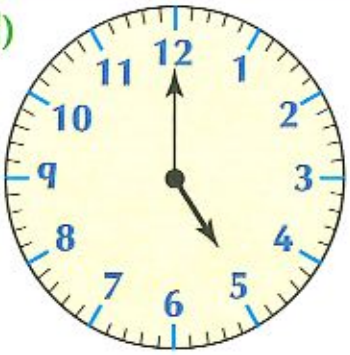

a c_____

(e)

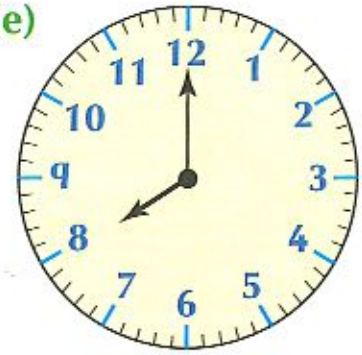

a c_____

(f)

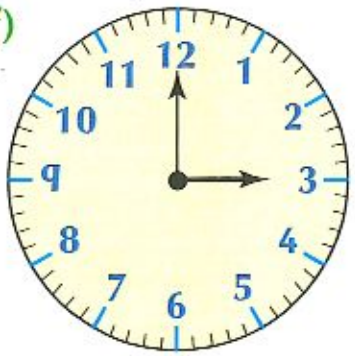

a _____

(g)

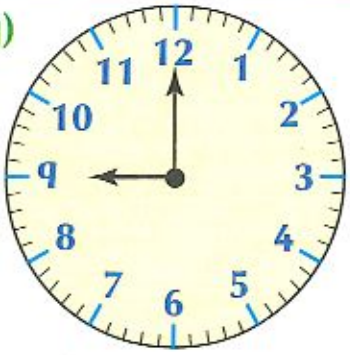

(h)

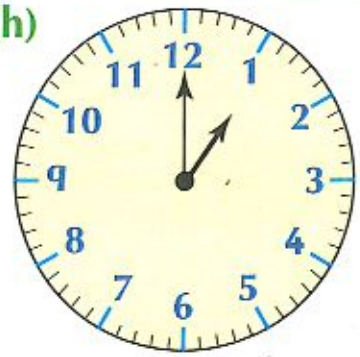

(i)

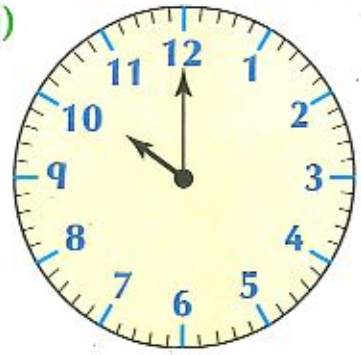

(j)

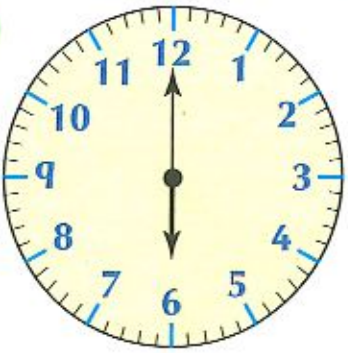

(k)

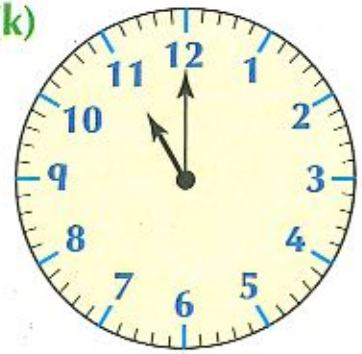

(l)

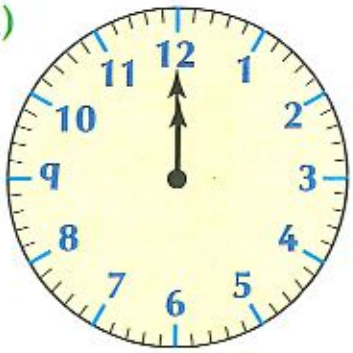

2

am – Tarraing na lámha.

(a)

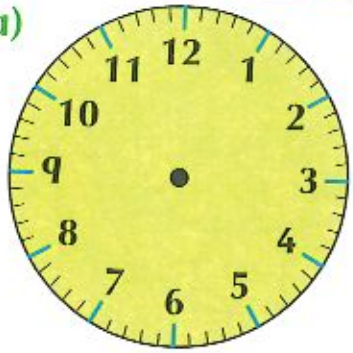

4 a chlog

(b)

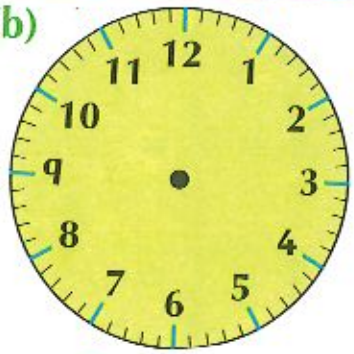

2 a chlog

(c)

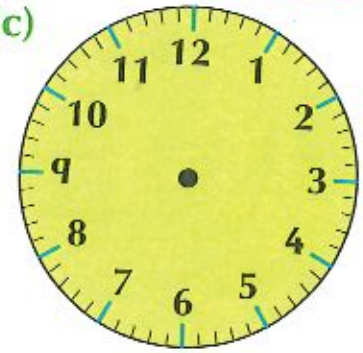

10 a chlog

(d)

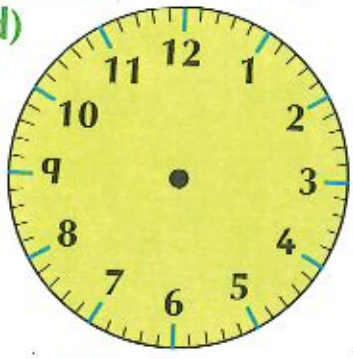

6 a chlog

(e)

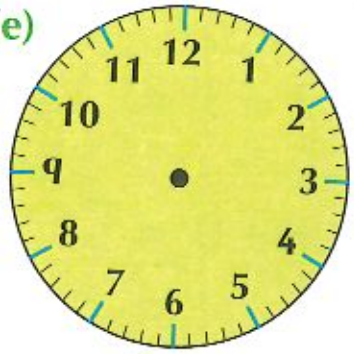

12 a chlog

(f)

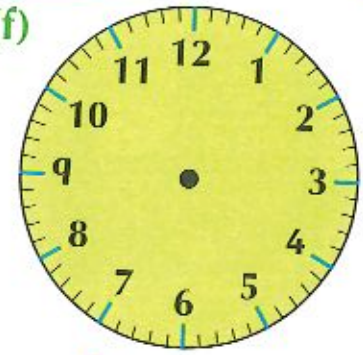

9 a chlog

Tarraing na lámha

(g)

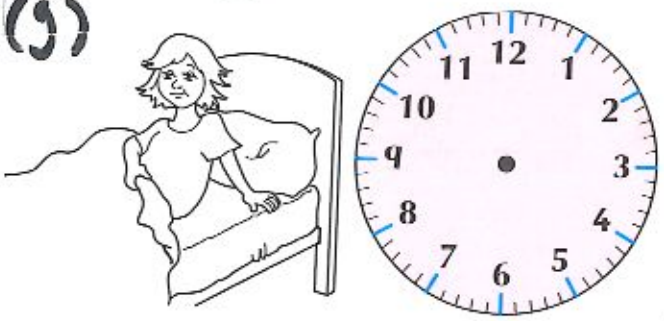

8 a chlog

(h)

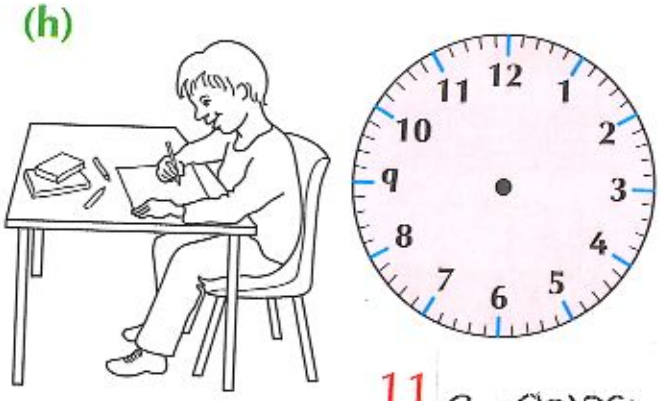

11 a chlog

(i)

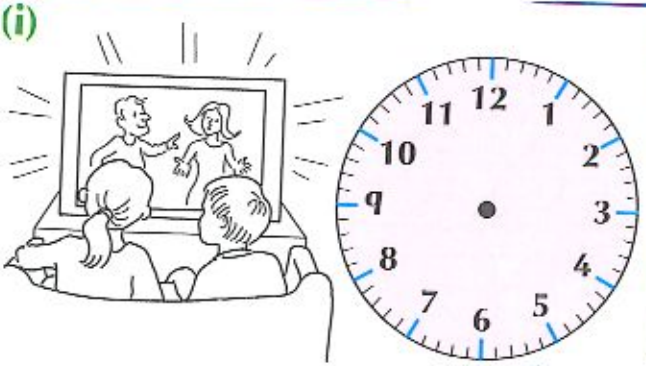

5 a chlog

(j)

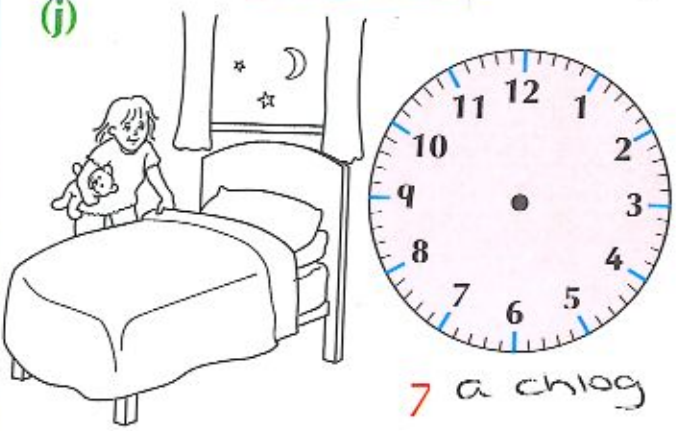

7 a chlog

3.

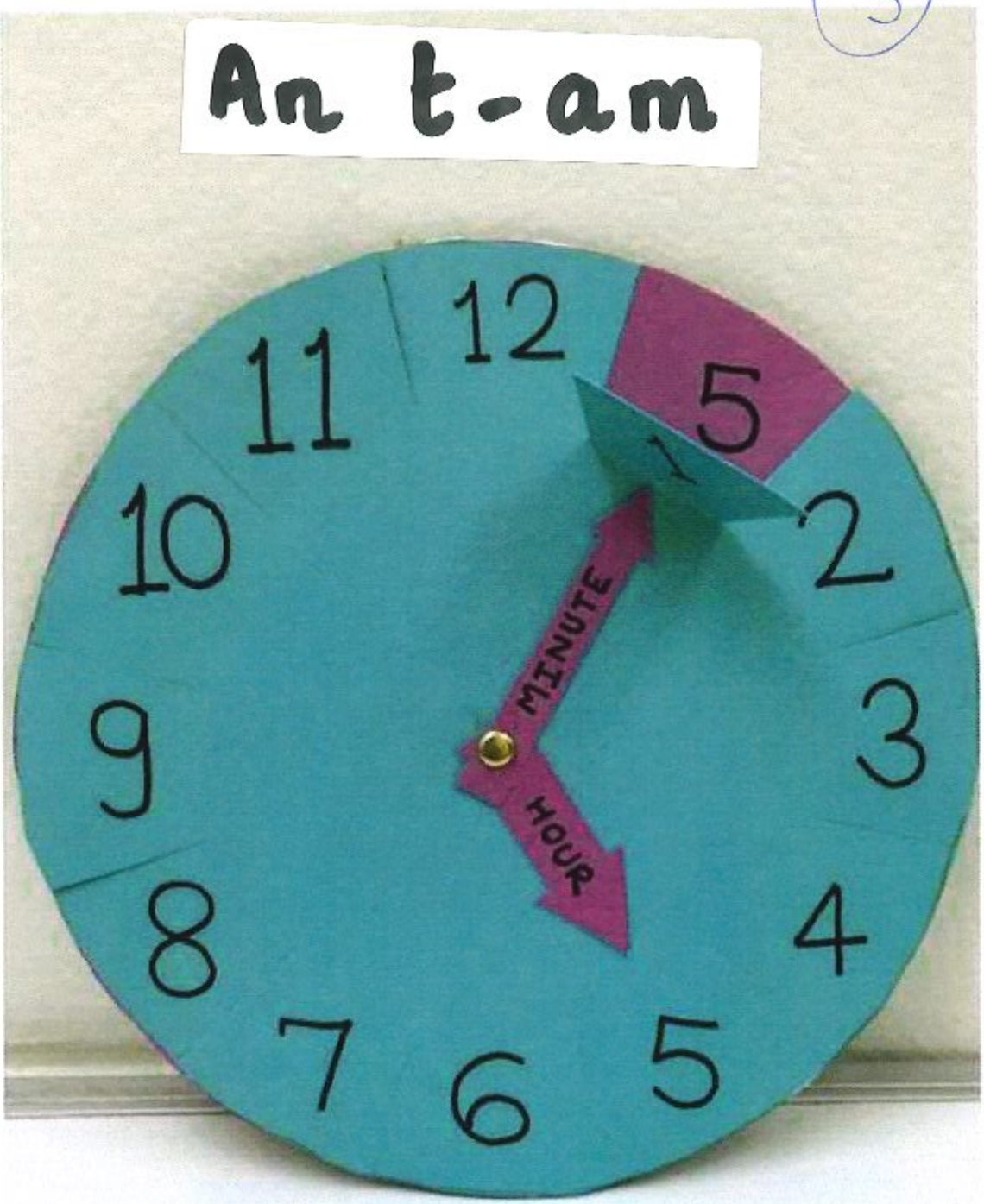

An t-am

clog

4

1 2 3 4 5 6 7 8 9 10

(a) 2 + 3 = ____ 3 + 4 = ____ 2 + 5 = ____

(b) 6 + 2 = ____ 1 + 3 = ____ 3 + 2 = ____

(c) 2 + 4 = ____ 2 + 6 = ____ 4 + 4 = ____

(d) 5 + 2 = ____ 3 + 3 = ____ 3 + 5 = ____

(e) 4 + 3 = ____ 6 + 0 = ____ 5 + 3 = ____

(f) 3 + 3 = ____ 6 + 1 = ____ 1 + 7 = ____

Ainm _

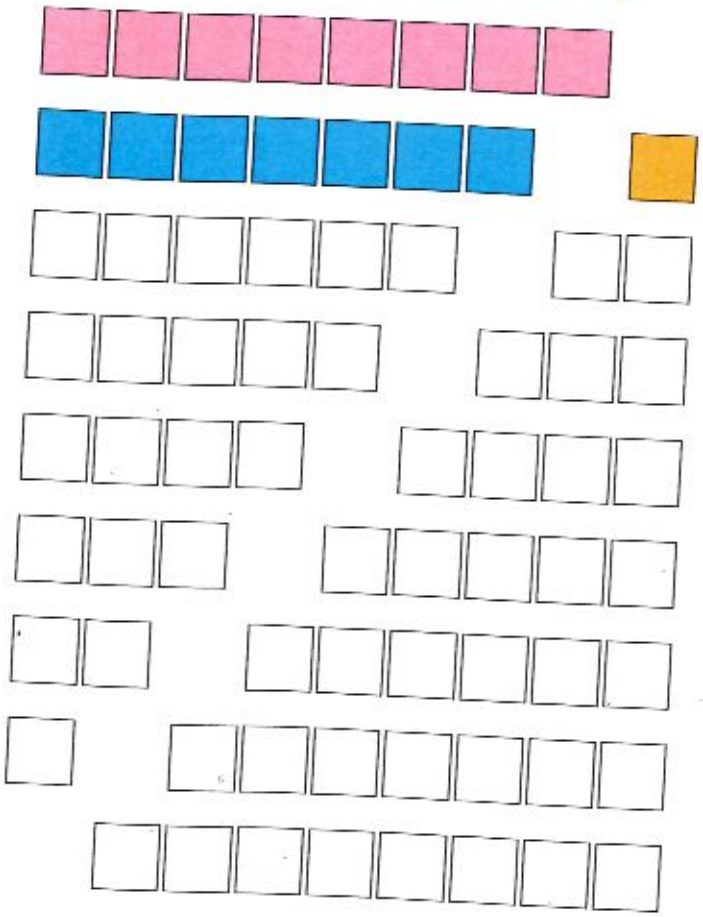

8 + 0 = ____

7 + ____ = ____

____ + ____ = ____

____ + ____ = ____

____ + ____ = ____

____ + ____ = ____

____ + ____ = ____

____ + ____ = ____

____ + ____ = ____

____ + ____ = ____

Bileoga scríbhneoireachta slachtmhara le preab coinín

Preab Coinín!

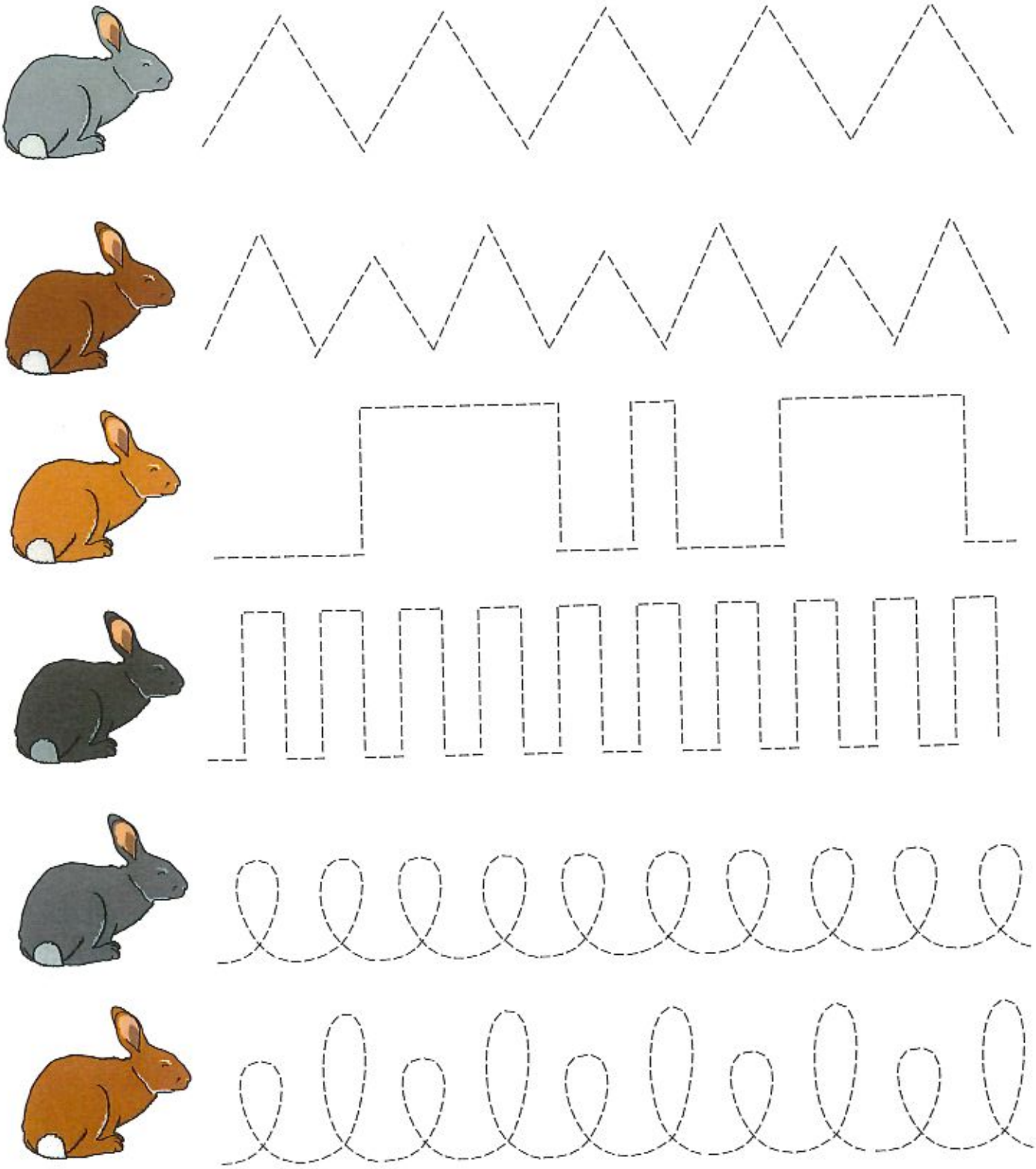

Bileog Ubh Chásca: Dathaigh leis na huimhreacha

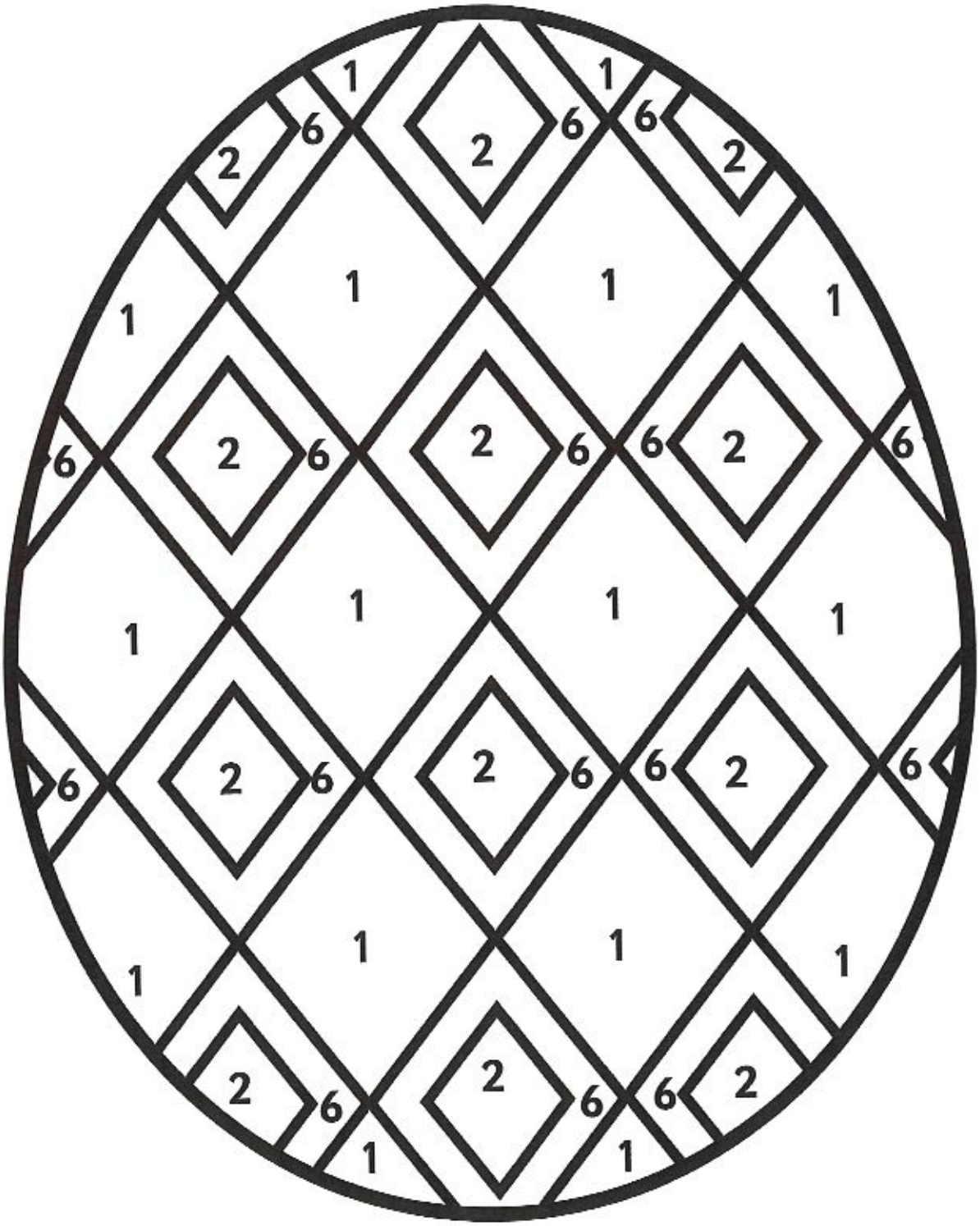

1 = buí	2 = oráiste	3 = gorm	4 = dearg
5 = corcra	6 = glas	7 = bándearg	8 = dubh

Bileog Ubh Chásca: Dathaigh leis na huimhreacha

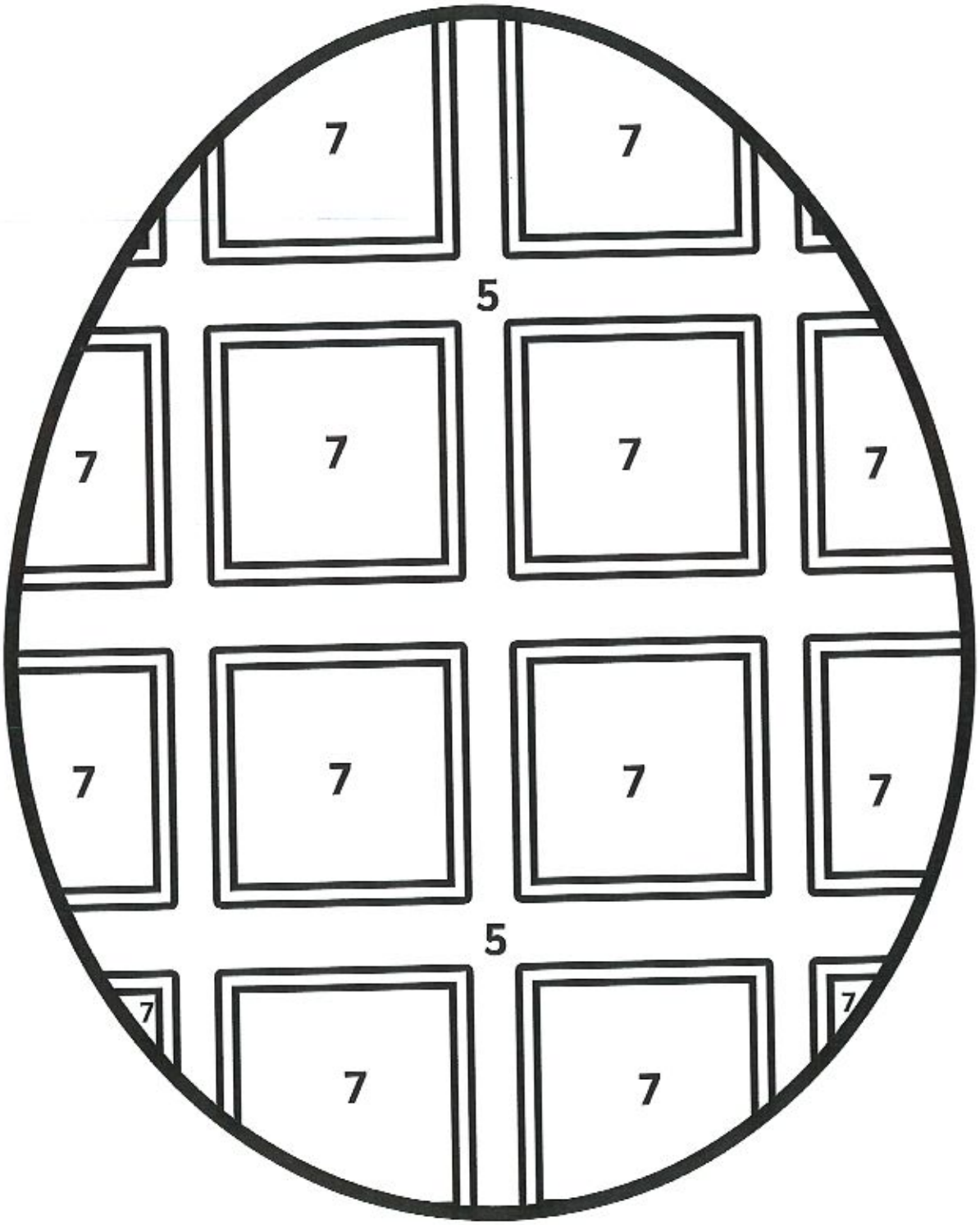

1 = buí	2 = oráiste	3 = gorm	4 = dearg
5 = corcra	6 = glas	7 = bándearg	8 = dubh

Bileog Ubh Chásca: Dathaigh leis na huimhreacha

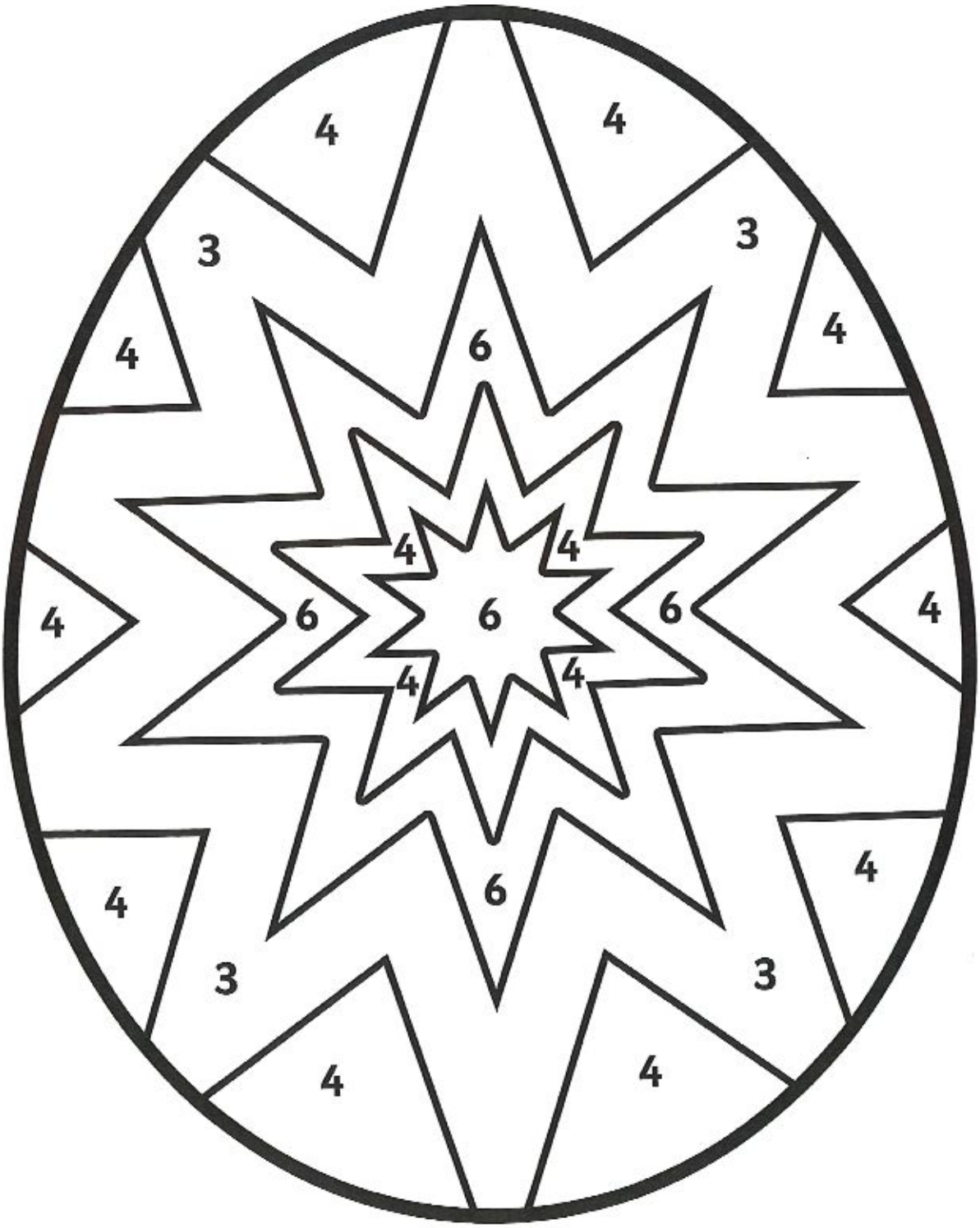

1 = buí	2 = oráiste	3 = gorm	4 = dearg
5 = corcra	6 = glas	7 = bándearg	8 = dubh

Bileog Ubh Chásca: Dathaigh leis na huimhreacha

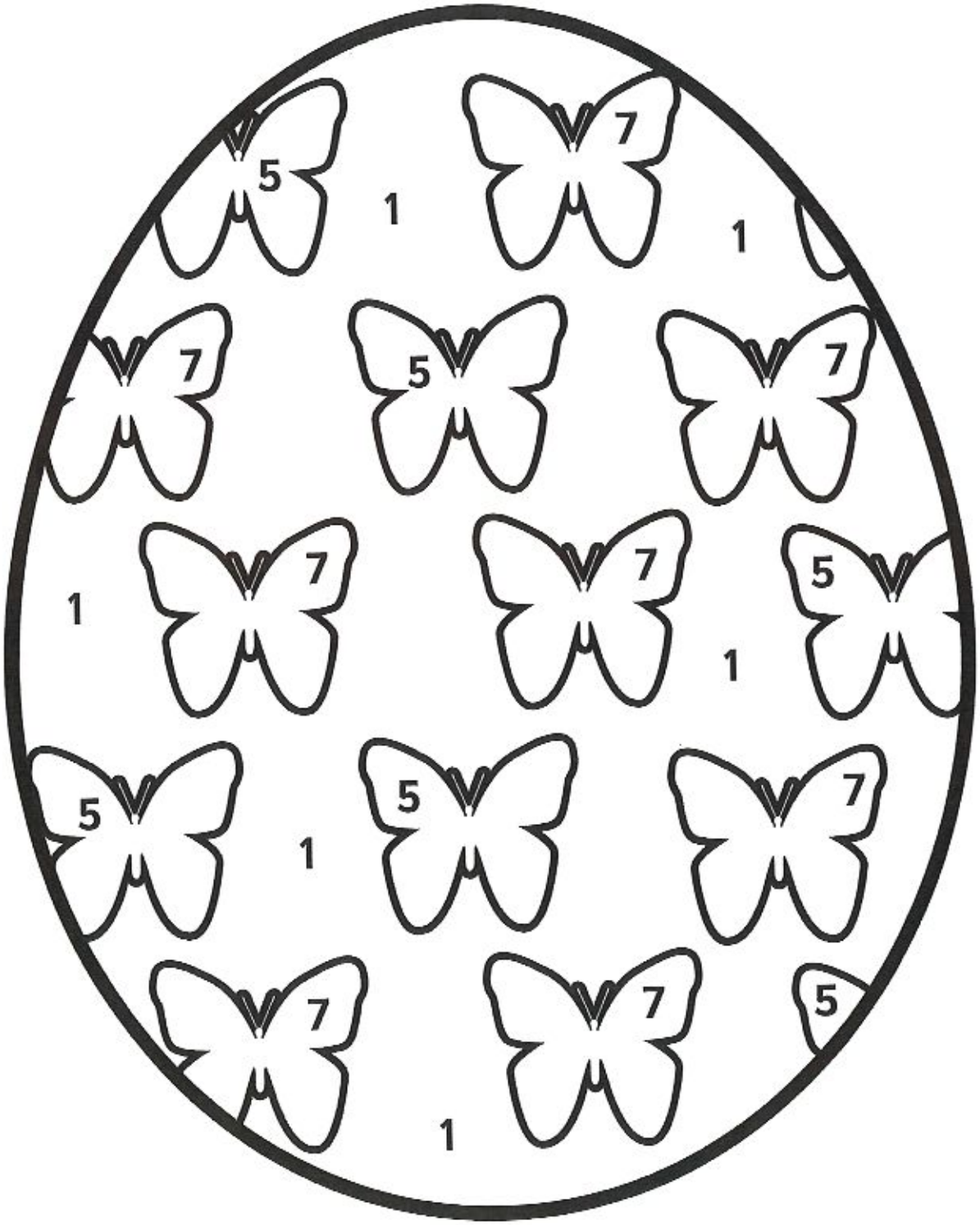

1 = buí	2 = oráiste	3 = gorm	4 = dearg
5 = corcra	6 = glas	7 = bándearg	8 = dubh

Bileog Ubh Chásca: Dathaigh leis na huimhreacha

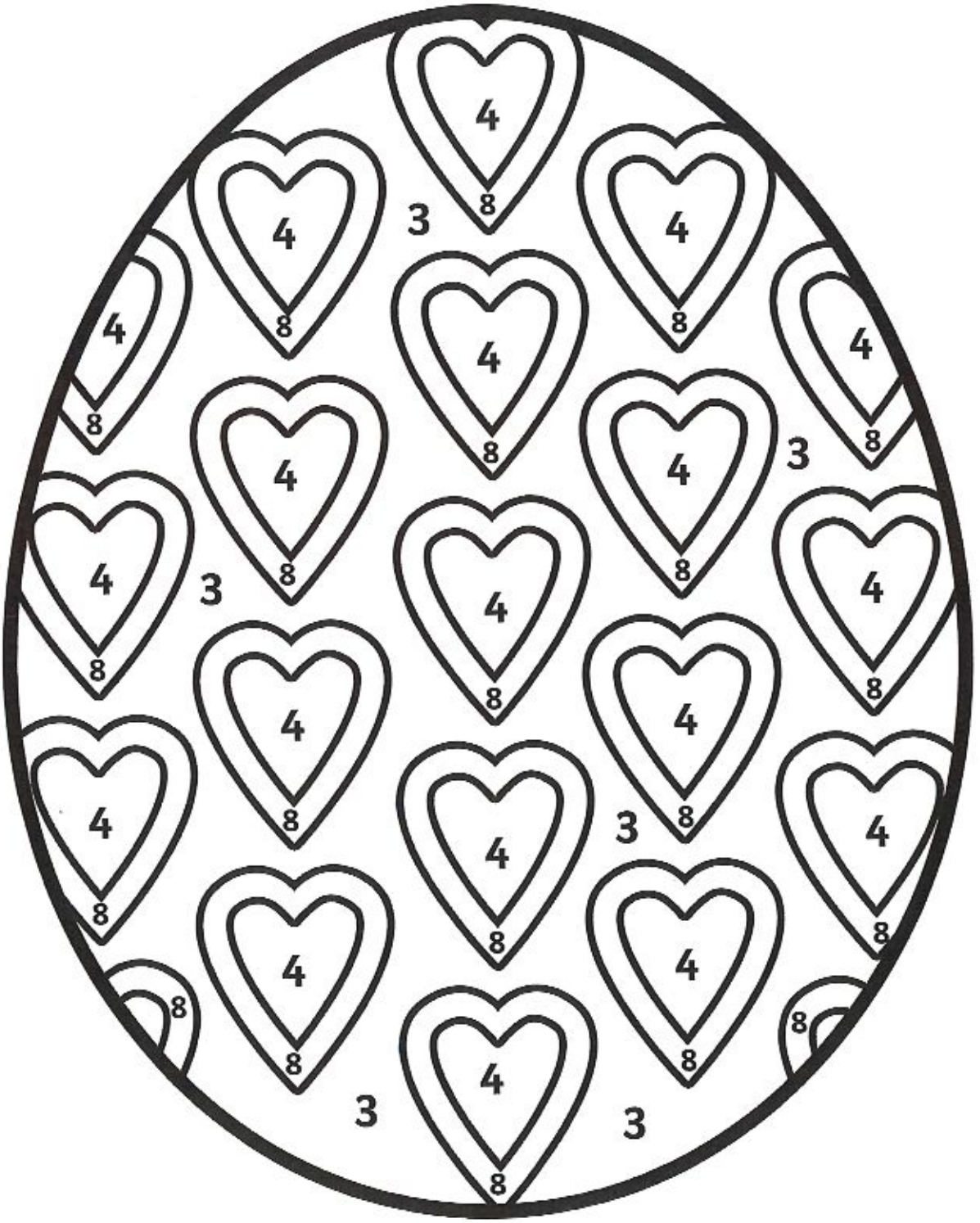

1 = buí	2 = oráiste	3 = gorm	4 = dearg
5 = corcra	6 = glas	7 = bándearg	8 = dubh

Bileog Ubh Chásca: Dathaigh leis na huimhreacha

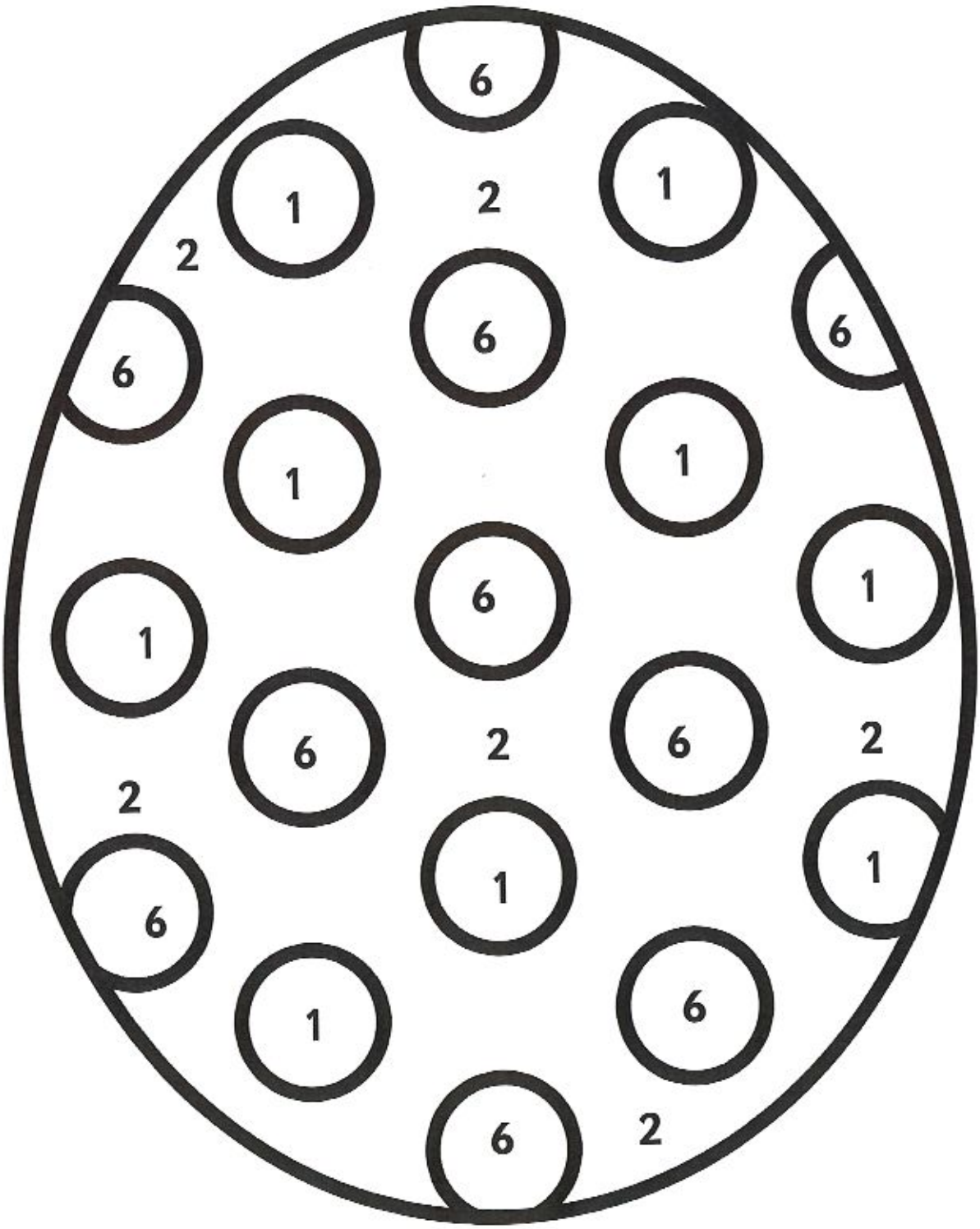

1 = buí	2 = oráiste	3 = gorm	4 = dearg
5 = corcra	6 = glas	7 = bándearg	8 = dubh

Beannachtaí na Cásca ort!

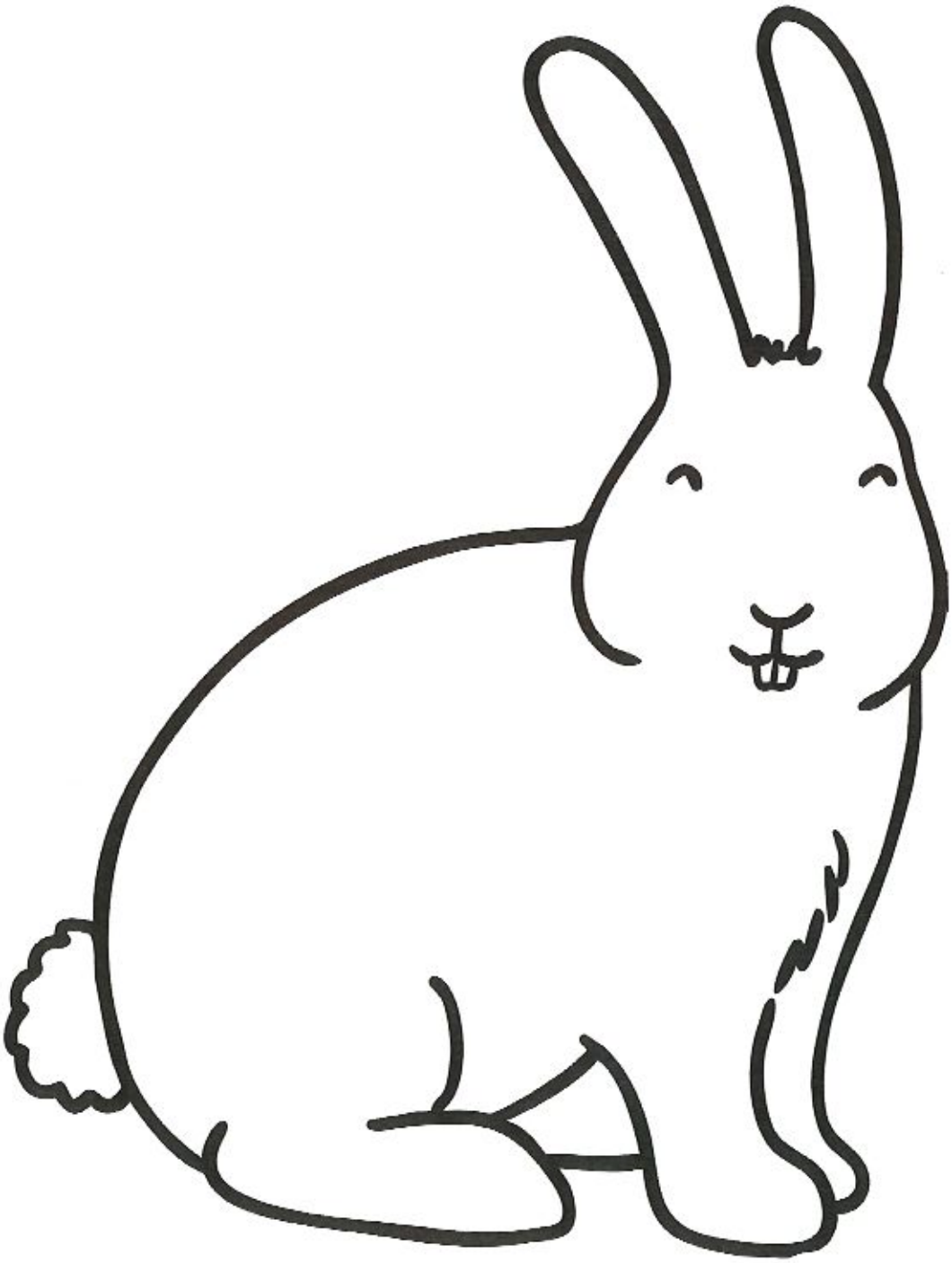

twinkl

visit twinkl.com